Carnival jewellery

44

Fractions: $\frac{1}{6}$, $\frac{1}{7}$, $\frac{1}{8}$, $\frac{1}{9}$

1

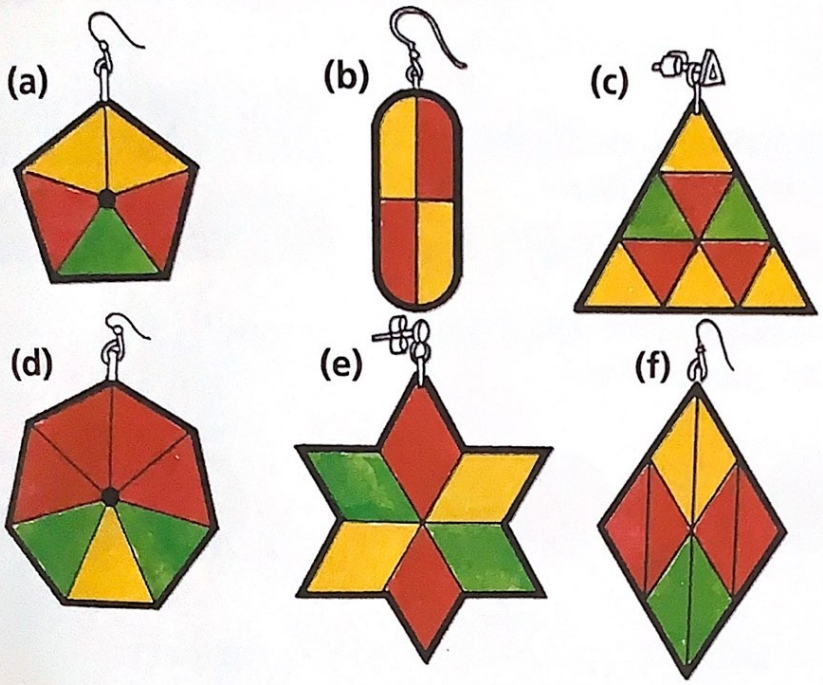

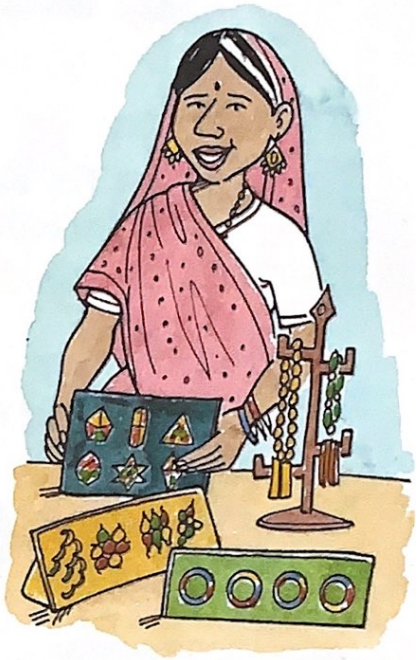

For each ear-ring, write
- the number of equal parts
- the fraction coloured red.

2

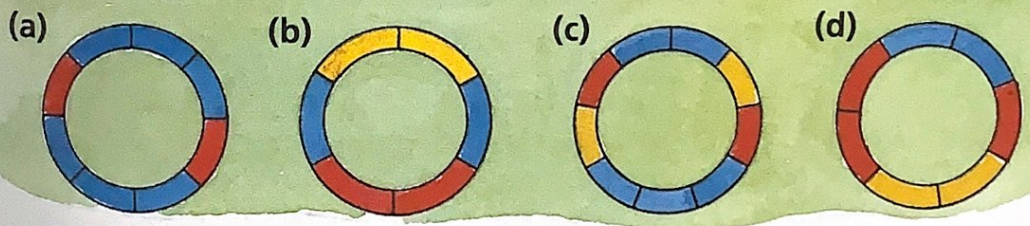

For each bracelet, write the fraction which is
- coloured blue
- **not** coloured blue.

3

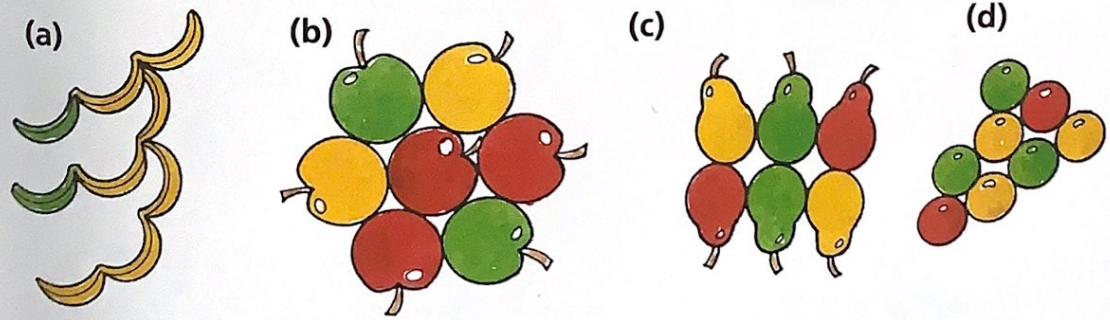

For each brooch, write the fraction **not** coloured green.

4 Design a piece of jewellery and colour $\frac{4}{9}$ of it blue.