Name .....

Fractions of a shape

What fraction of each shape is shaded?

1.

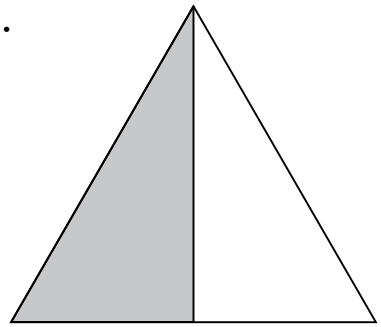

$\frac{1}{2}$

2.

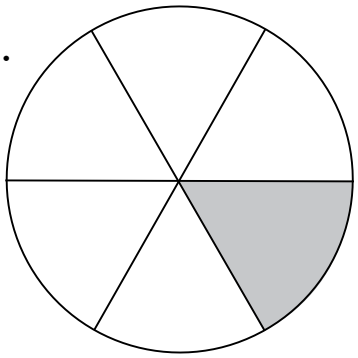

3.

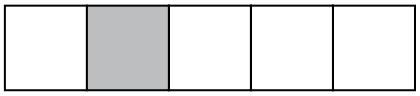

4.

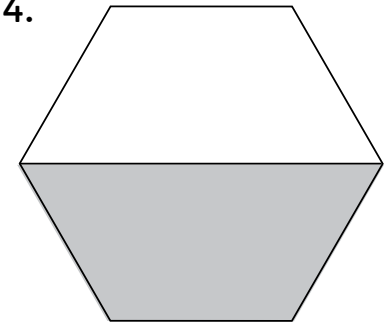

5.

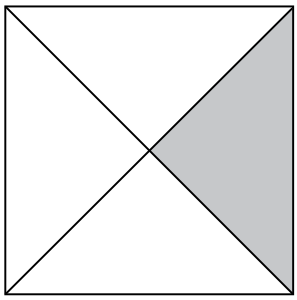

6.

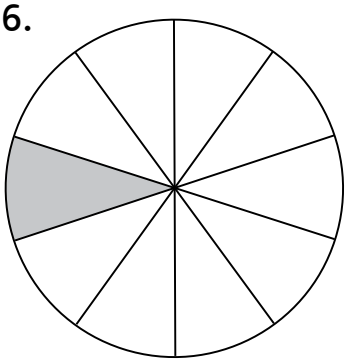

7.

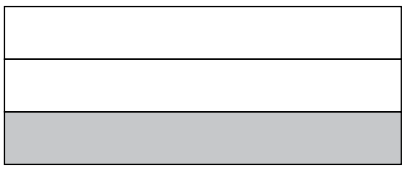

I can identify fractions of shapes and record them

Heinemann Active Maths Second Level Exploring Number PPM © Pearson Education Limited 2010