Question Bank F1.1a

This child has sorted pictures into groups.

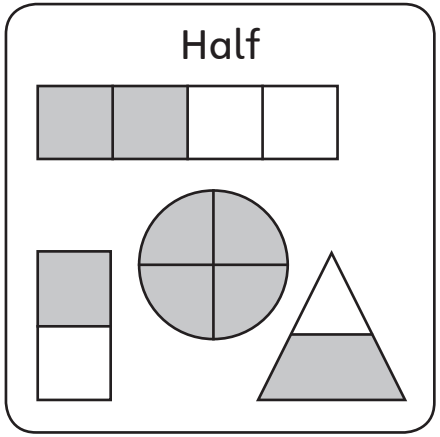

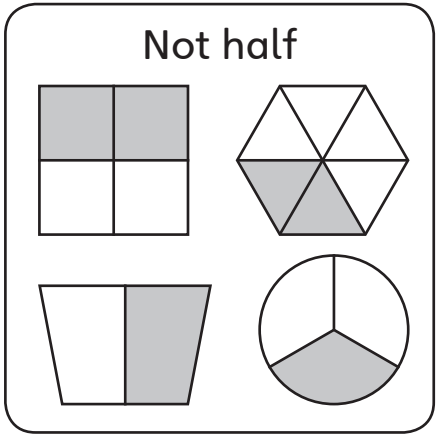

Ring the pictures which are in the wrong group.

Complete these calculations.

$\frac{1}{2}$ of 10 =

$\frac{1}{2}$ of 22 =

$\frac{1}{2}$ of 18 =

$\frac{1}{2}$ of ____ = 24

$\frac{1}{2}$ of ____ = 30

$\frac{1}{2}$ of 19 =

$\frac{1}{2}$ of 21 =

$\frac{1}{2}$ of ____ = 12 r 1

I think **My teacher thinks**

Heinemann Active Maths First Level Assessment © Pearson Education Limited 2012

Question Bank F1.1b

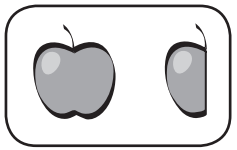

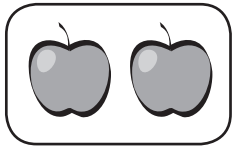

Draw a line to match the fractions.

$3\frac{1}{2}$

4 halves

5 halves

7 halves

$2\frac{1}{2}$

One and a half

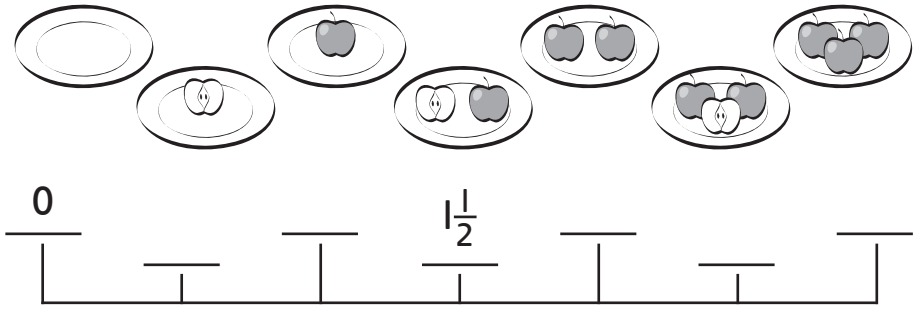

Complete this number line.

I think **My teacher thinks**

Heinemann Active Maths First Level Assessment © Pearson Education Limited 2012