Question Bank TI.5b

Draw hands on the clock faces to show these times.

Quarter past 5 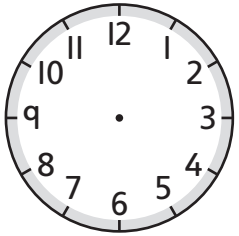	Quarter to 4 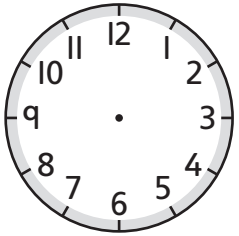
Quarter to 12 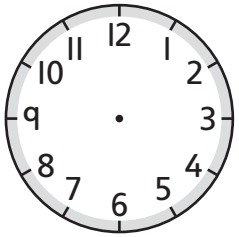	Quarter past 6 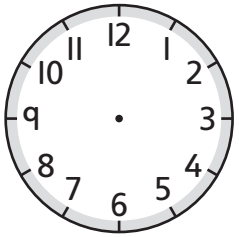
Quarter past 9 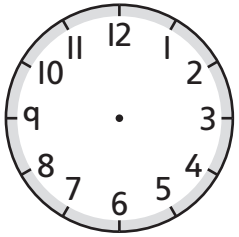	Quarter to 1 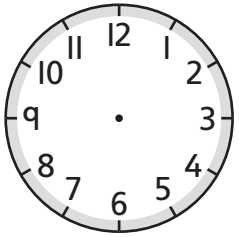

I think 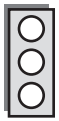 **My teacher thinks** 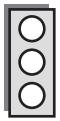

Heinemann Active Maths First Level Assessment © Pearson Education Limited 2012

Question Bank TI.5b

Write numbers on the digital clocks to show these times.

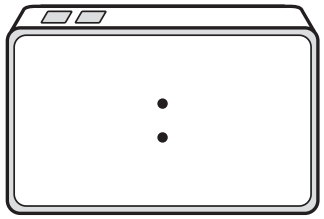 Quarter past 6	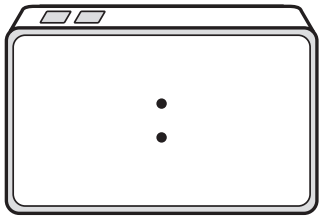 Quarter past 9
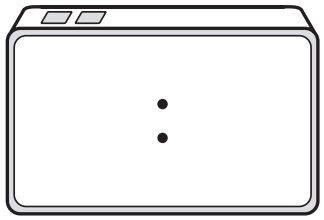 Quarter to 4	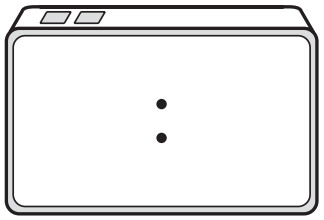 Quarter to 3
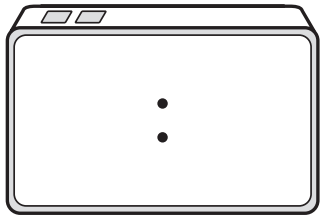 Quarter past 12	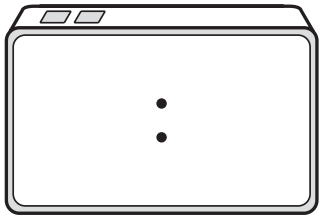 Quarter to 7

I think 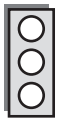 **My teacher thinks** 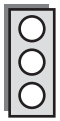

Heinemann Active Maths First Level Assessment © Pearson Education Limited 2012