Chapter 5

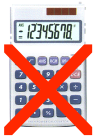

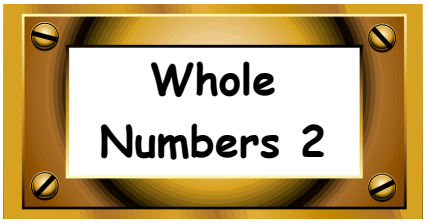

Exercise 1

1. **COPY** and complete each calculation :-

a 89 × 4 **b** 57 × 8 **c** 160 × 9 **d** 370 × 6

e 73 x 5 **f** 18 x 9 **g** 190 x 6 **h** 860 x 7

2. **a** What is the cost of **6** new tyres if one tyre costs £29 ?

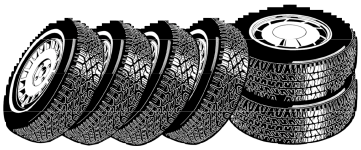

b

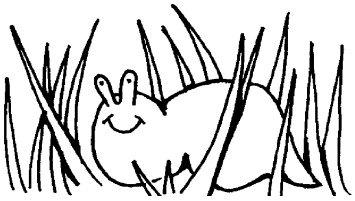

A slug crawls 8 cm in one minute.

At the same speed, how far will it travel in **35** minutes ?

3. What is :-

a **double** 7 **b** **double** 28 **c** **treble** 9 **d** **treble** 16 ?

4.

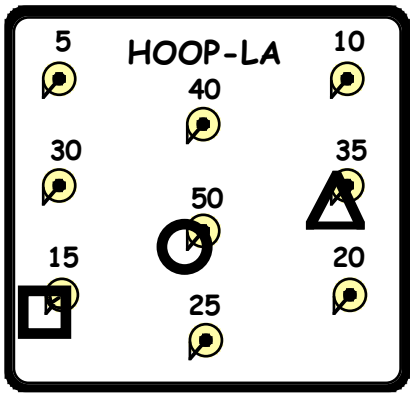

In this "funfair" game, you throw hoops at a board to win prizes.

A **round** hoop counts **SINGLE**

A **square** hoop counts **DOUBLE**

A **triangle** hoop counts **TREBLE**

a What was the score from the **round** hoop ?

b What was the score from the **square** hoop ?

c What was the score from the **triangle** hoop ?

d What was the **TOTAL score** ?

5.

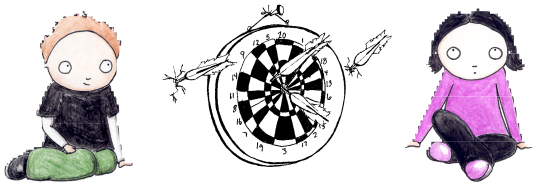

Nick and Lucy are having a game of darts. Here is how they scored :-

- **Nick** - treble 8 - double 13 - single 14.
- **Lucy** - treble 9 - double 8 - single 19.

a What was Nick's **TOTAL score** ?

b What was Lucy's **TOTAL score** ?

c Who won and by how much ?

Exercise 2

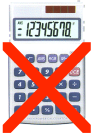

1. **COPY** and complete each calculation :-

a $4\overline{)96}$ **b** $6\overline{)288}$ **c** $5\overline{)620}$ **d** $7\overline{)259}$

e $9\overline{)522}$ **f** $8\overline{)296}$ **g** $3\overline{)918}$ **h** $2\overline{)976}$

2. Do the following divisions :-

a $42 \div 7$ **b** $6\overline{)252}$ **c** $\frac{85}{5}$ **d** 3 into 711.

3. **Show your working in all of the following questions :-**

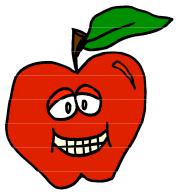

a **3** apples cost 57p.

What is the cost of **1** apple ?

b

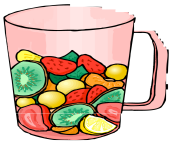

8 jugs of fruit weigh 304 kg.

What will **1** jug weigh ?

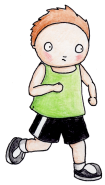

c Nick runs **6 hundred** metres. It takes him 162 seconds.

How long would it take him to run **1 hundred** metres running at the same speed ?

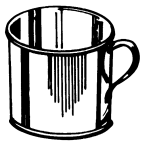

d I poured **5** cans of water over my plants.
Altogether this was 375 centilitres.

How many centilitres of water does **1** can hold ?

4. **COPY** and complete :-

a "To divide by **6**, I could divide by **2**, then divide by ....."

b "To divide by **8**, I could divide by **4**, then divide by ....."

c "To divide by **15**, I could divide by **3**, then divide by ....."

5. Find the answers to these by following the instructions :-

a Find 184 ÷ 8 by dividing by **2**, then dividing your answer by **4**.

b Find 612 ÷ 9 by dividing by **3**, then dividing your answer by **3**.

c Find 312 ÷ 12 by dividing by **2**, then by **2** again then dividing your answer by **3**.

Exercise 3

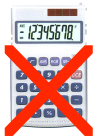

1. Write down the answers to these :-

a 38 x 10 **b** 66 x 10 **c** 10 x 19 **d** 75 x 10

e 10 x 541 **f** 678 x 10 **g** 220 x 10 **h** 10 x 604

2. **a** A doughnut costs 54p.

What will a box of **10** doughnuts cost ?

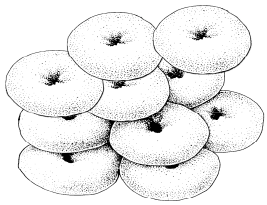

b

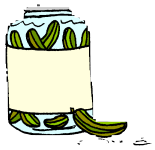

A large jar of pickles weighs 402 grams.

What will a box holding **10** jars weigh ?

3.

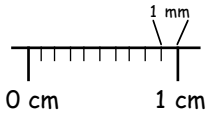

There are **10** millimetres in **1** centimetre.

How many millimetres are there in :-

a 8 cm **b** 63 cm **c** 907 cm ?

4. There are **ten** 10 pence coins in £1.

How many 10 pence coins are there in :-

a £7 **b** £73 **c** £85·30 ?

Exercise 4

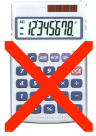

1. Write down the answers to the following :-

   a $10\overline{)190}$ **b** $10\overline{)700}$ **c** $10\overline{)8000}$ **d** $10\overline{)2020}$

   e $950 \div 10$ **f** $\frac{1}{10}$ of 6000 **g** 10 into 1840 **h** $\frac{3070}{10}$

2. There are **10** millimetres in **1** centimetre.

   How many centimetres are there in :-

   a 60 mm **b** 500 mm **c** 990 mm ?

3. Raffle tickets were sold in strips of 10.

   If 550 raffle tickets were sold altogether, how many strips was that ?

4.

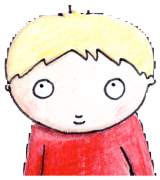

Ben's aunt Jean left £8000 in her will.
   Ben got **a tenth** of this amount.

   How much did Ben get ?

5. 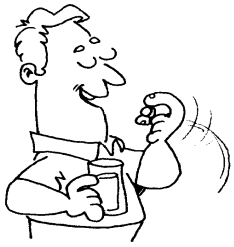

   A medicine bottle holds 400 ml of cough mixture.

   - A measuring cup holds a **tenth** of a bottle.
   - A spoon holds a **tenth** of a measuring cup.

   How many millilitres does the spoon hold ?

Exercise 5

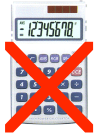

1. **COPY** and complete the following :-

   a **56** lies between 50 and 60. It is closer to .....

   b **163** lies between 160 and ..... It is closer to .....

   c **288** lies between 280 and ..... It is closer to .....

   d **801** lies between ..... and ..... It is closer to .....

2. Round each of the following to the **nearest 10** :-

a 37 —>	**b** 91 —>	**c** 28 —>	**d** 74 —> .....
e 136 —>	**f** 241 —>	**g** 819 —>	**h** 524 —> .....
i 35 —>	**j** 295 —>	**k** 701 —>	**l** 666 —> .....

3. **a** There were 117 penguins being kept at the zoo.

Round this to the nearest **10**.

b It is 473 miles from my home by train to Elgin.

Round this to the nearest **10** miles.

c The house in which I stayed in Australia was only 288 metres from the opera house.

Round this to the nearest **10** metres.

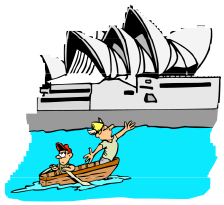

d When we weighed our pet dog we found her to be 125 pounds.

What is her weight to the nearest **10** pounds ?

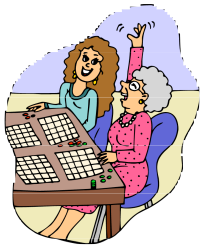

e On holiday, when a Bingo win was shared, each person received 199 euros.

Round this to the nearest **10** euros.

Exercise 6

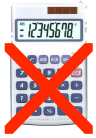

1. Round each number to the **nearest 10**, then complete the calculation :-
(<u>the first one is done for you</u>)

a 42 + 27
= 40 + 30
= <u>70</u>

b 44 + 68

c 291 – 189

d 703 – 538

e 199 + 255

f 976 – 499

g 795 – 284

2. **Round** each pair of numbers to the **nearest 10** and then **estimate** the answer :-

a 28 + 34 **b** 78 + 71 **c** 52 + 55 **d** 152 – 127

3.

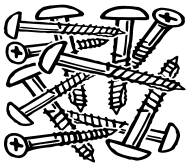

John kept 355 screw nails in a tin.
He dropped 289 of them down a drain.

Estimate how many screw nails he had left.

Exercise 7

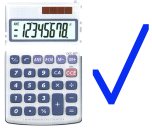

In every question, **YOU** must decide to use "+", "–", "×" or "÷".

Write down and show what calculation you are doing.

1.

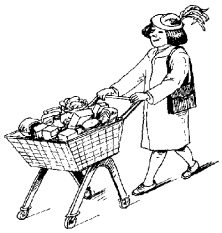

Dave and Joan went to the supermarket with **£134**.
They bought **£119** worth of messages.

How much money had they left ?

2. 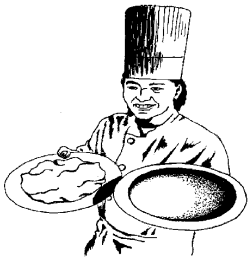

Mrs Davis organised a night out at a restaurant.

She was there with 15 of her friends.

The total cost of £352 for the evening was split equally amongst **everyone**.

What was the cost for one person ?

3.

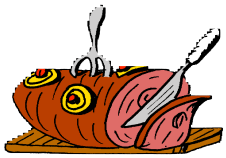

Arnie bought :-

- 6 thick slices of ham at 85p each
- 4 chicken drumsticks at 57p each and
- 5 kebabs at 83p each.

How much did all this cost him **altogether** ?

4. 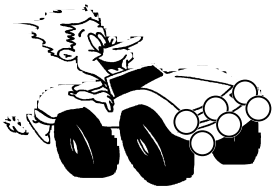

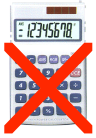

A hot rod car has 6 fog lamps.

Each transporter lorry can hold 8 hot rod cars.

The car ferry can carry 3 transporters lorries.

How many fog lamps that there altogether on 2 ferries ?

Revision Exercise

1. **COPY** and complete each calculation :-

a $\begin{array}{r} 56 \\ \times\ 7 \\ \hline \end{array}$ **b** $\begin{array}{r} 180 \\ \times\ 9 \\ \hline \end{array}$ **c** $8\overline{)376}$ **d** $7\overline{)917}$

2. **a** What is the cost of **5** tyres if one tyre costs £39 ?

b 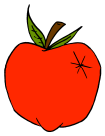

6 boxes of apples weigh 276 kg.

What will **1** box weigh ?

3. What is :-

a double 9 **b** double 27 **c** treble 8 **d** treble 17 ?

4. Find 272 ÷ 8 by dividing by **2**, then dividing your answer by **4**.

5. Write down the answers to the following :-

a 64 x 10 **b** 813 x 10 **c** 180 ÷ 10 **d** 7500 ÷ 10

6.

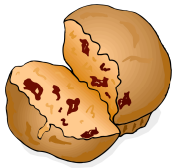

a A muffin costs 62p in Asdos.

What will a pack of **10** muffins cost ?

b A packet of Evertine Mints contains 10 large nippy mints.

Charles had lots of mints ..... 210 ! How many packets had he bought ?

7. **COPY** the following and round each one to the **nearest 10** :-

a 16 —> ..... **b** 82 —> ..... **c** 65 —> ..... **d** 399 —> .....

8. Dorothy's mum is a nurse.

She and her mum live only 177 metres from their local health centre.

Round this distance to the nearest **10** metres.

9. First, round each number below to the **nearest 10.**

Then find an **approximate** answer to each question :-

a 61 + 38 **b** 33 + 59 **c** 392 – 178 **d** 608 – 523

In each of the questions 10 to 12, **YOU** must decide whether to use **+**, **–**, **×**, or **÷**.

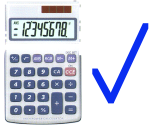

Write down and show what calculation you are doing.

10. Alf and Debbie went to an electrical store to buy a DVD player for **£127**. That day, the player which they liked was on special offer at **£28** less.

How much did they pay for the DVD player ?

11.

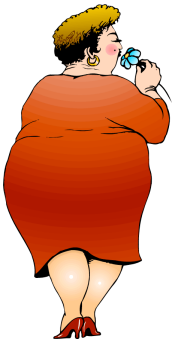

Mrs Dorrian organised a night out at the theatre for her drama group.

She was there, along with 12 other people.

The total cost of £351 for the evening was split equally amongst **everyone**.

What was the cost for each person ?

12. Davie bought :-

- 5 frogs legs at 65p each
- 3 small salmon steaks at 89p each
- 7 baby oysters at 97p each.

How much did this cost him **altogether** ?