Jack in the Box

Activity Sheet

Name: _____ Class: _____

Write the missing numbers for each pattern.

1. 5 6 7 ___ ___

2. 1 ___ ___ 4 5

3. 5 ___ ___ 8 9

4. 3 4 5 ___ ___

5. ___ ___ 4 5 6

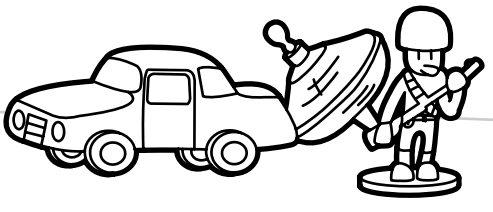

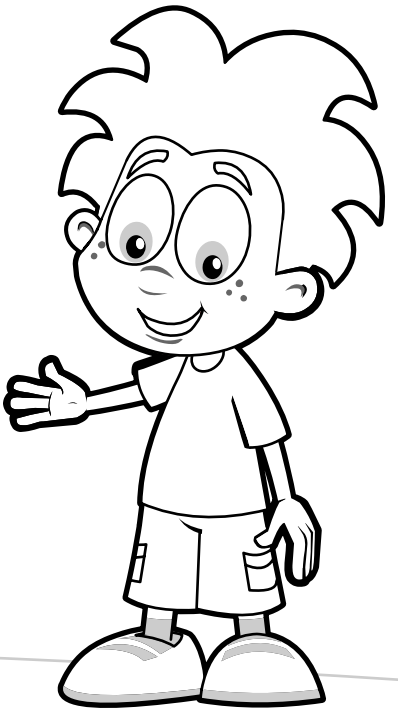

© EducationCity.com

This may be reproduced for class use within current subscriber institutions.