Share Bears

Activity Sheet

EducationCity.com

Name: _____ Class: _____

Double these amounts.

1

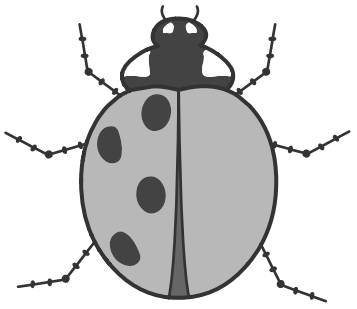

Double 4 = _____

2

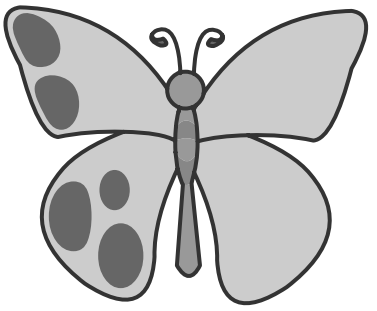

Double 5 = _____

3

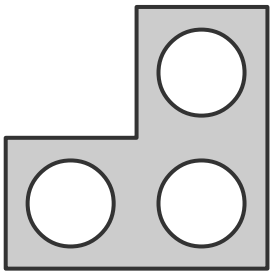

Double 3 = _____

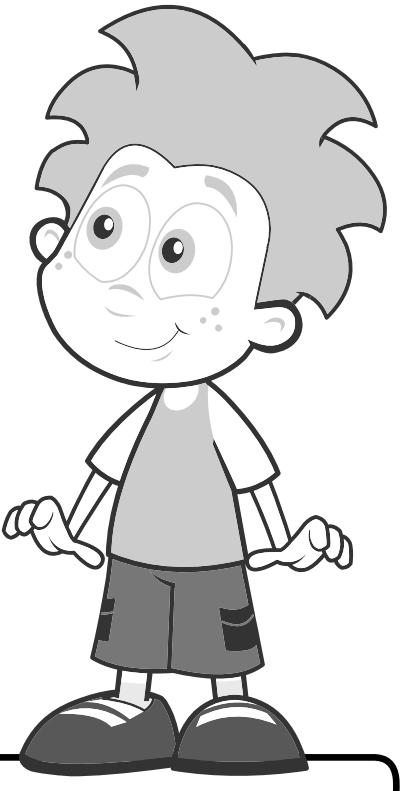

Circle half the teddy bears.

4

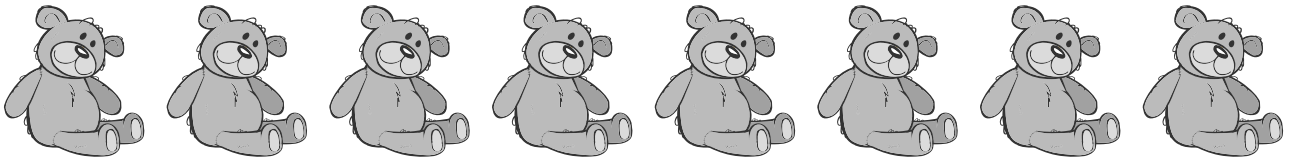

5

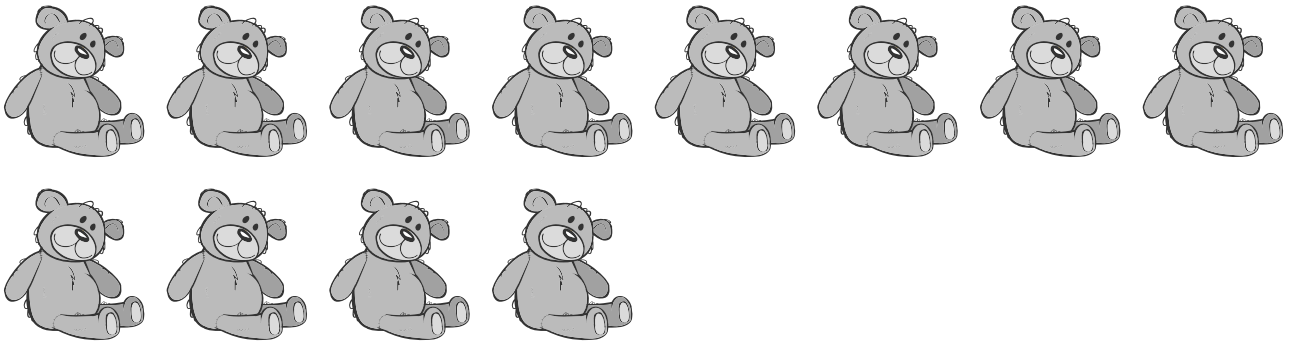

6

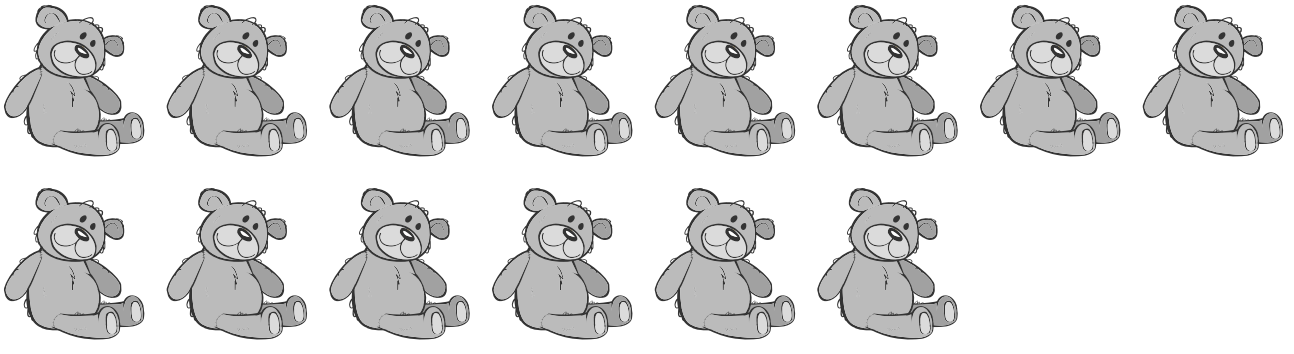

© EducationCity.com

This may be reproduced for class use within current subscriber institutions.