Tick Tock
Activity Sheet

EducationCity.com

Name: _____ Class: _____

Match the times to the clocks.

1 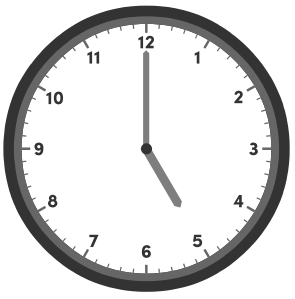

1 o'clock

2 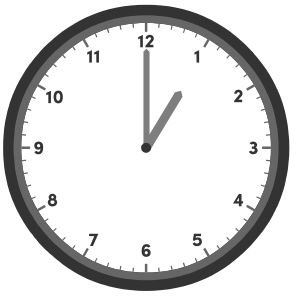

7 o'clock

3 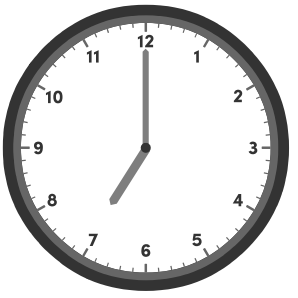

5 o'clock

4 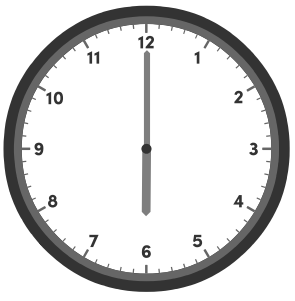

6 o'clock

5 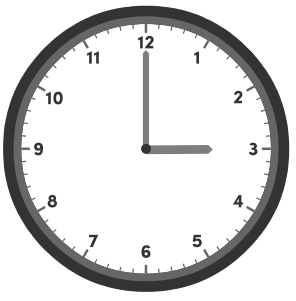

12 o'clock

6 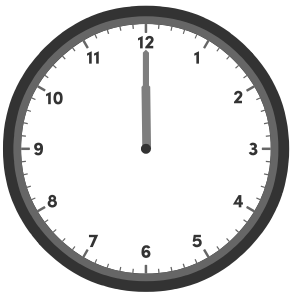

3 o'clock

Draw the hands on the clocks.

7 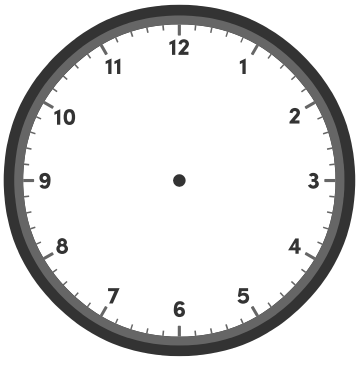

2 o'clock

8 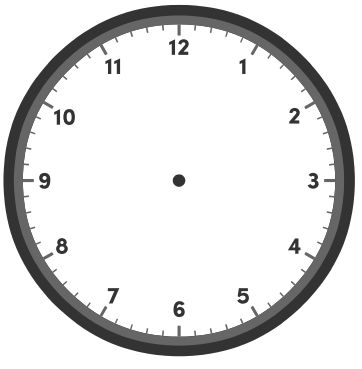

8 o'clock

9 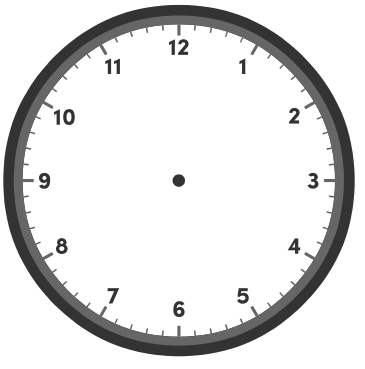

4 o'clock

10 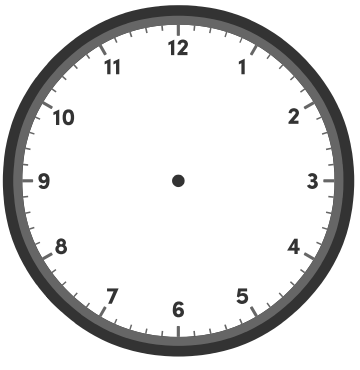

10 o'clock

11 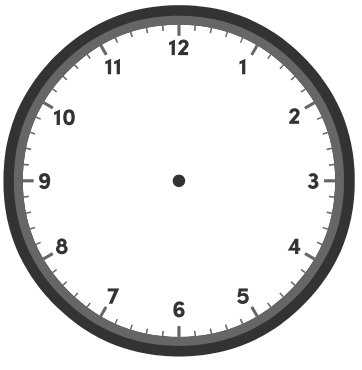

11 o'clock

12 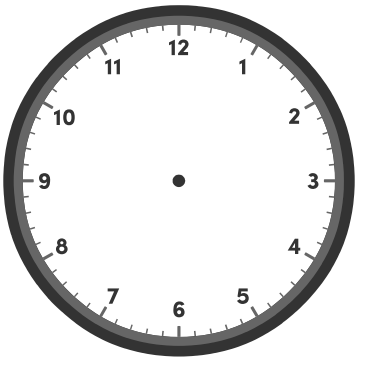

9 o'clock

© EducationCity.com
This may be reproduced for class use within current subscriber institutions.