Addition and Subtraction Fact Families to 10

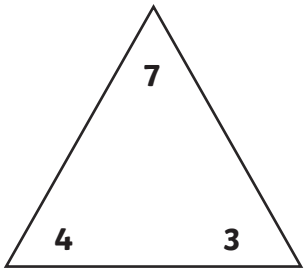

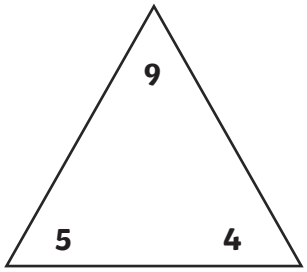

For each set of numbers, write four different addition and subtraction facts.

	+		=				+		=		
	+		=				+		=		
	-		=				-		=		
	-		=				-		=		

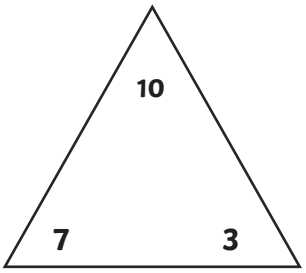

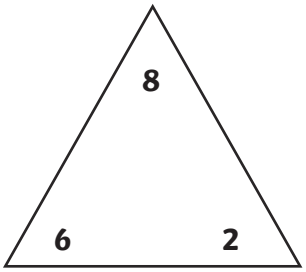

	+		=				+		=		
	+		=				+		=		
	-		=				-		=		
	-		=				-		=		

Addition and Subtraction Fact Families to 10 Answers

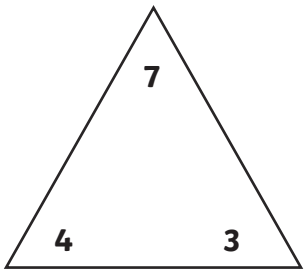

For each set of numbers, write four different addition and subtraction facts.

4	+	3	=	7
3	+	4	=	7
7	-	4	=	3
7	-	3	=	4

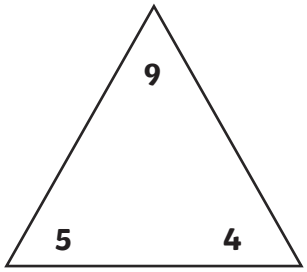

5	+	4	=	9
4	+	5	=	9
9	-	4	=	5
9	-	5	=	4

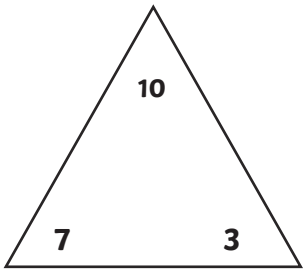

7	+	3	=	10
3	+	7	=	10
10	-	7	=	3
10	-	3	=	7

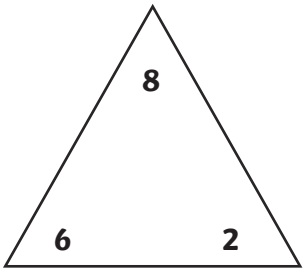

6	+	2	=	8
2	+	6	=	8
8	-	6	=	2
8	-	2	=	6

Addition and Subtraction Fact Families to 20

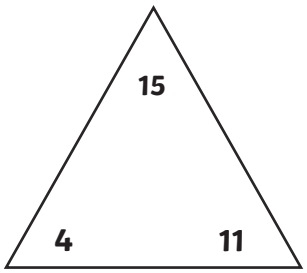

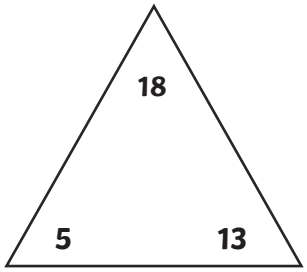

For each set of numbers, write four different addition and subtraction facts.

	+		=			+		=	
	+		=			+		=	
	-		=			-		=	
	-		=			-		=	

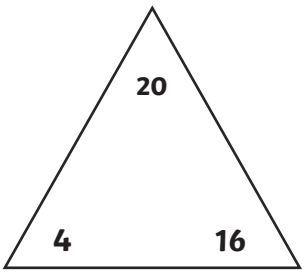

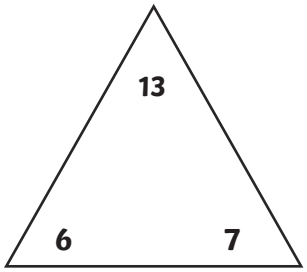

	+		=			+		=	
	+		=			+		=	
	-		=			-		=	
	-		=			-		=	

Addition and Subtraction Fact Families to 20 Answers

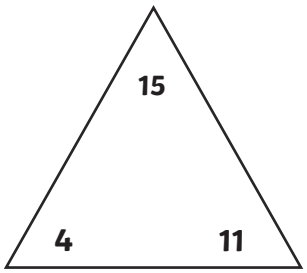

For each set of numbers, write four different addition and subtraction facts.

4	+	11	=	15
11	+	4	=	15
15	-	4	=	11
15	-	11	=	4

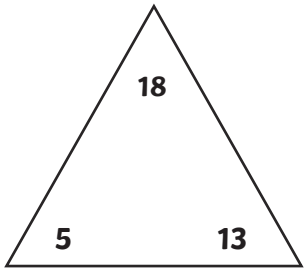

5	+	13	=	18
13	+	5	=	18
18	-	5	=	13
18	-	13	=	5

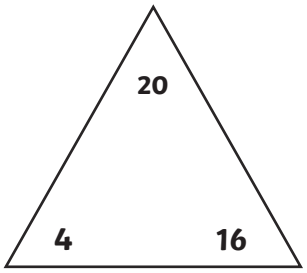

4	+	16	=	20
16	+	4	=	20
20	-	4	=	16
20	-	16	=	4

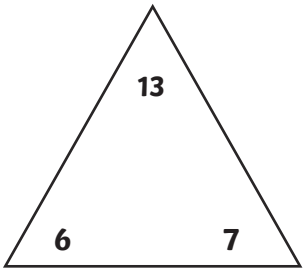

6	+	7	=	13
7	+	6	=	13
13	-	6	=	7
13	-	7	=	6

Addition and Subtraction Fact Families to 100

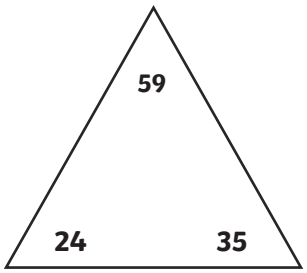

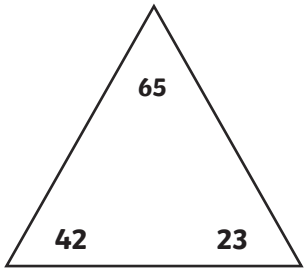

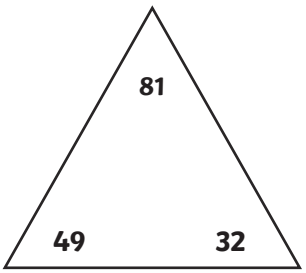

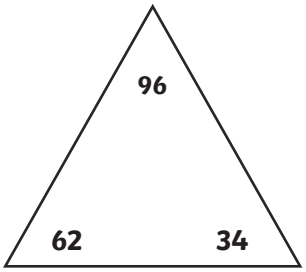

For each set of numbers, write four different addition and subtraction facts.

	+		=				+		=		
	+		=				+		=		
	-		=				-		=		
	-		=				-		=		

	+		=				+		=		
	+		=				+		=		
	-		=				-		=		
	-		=				-		=		

Addition and Subtraction Fact Families to 100 Answers

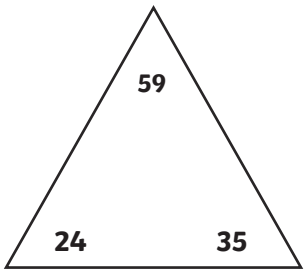

For each set of numbers, write four different addition and subtraction facts.

24	+	35	=	59
35	+	24	=	59
59	-	24	=	35
59	-	35	=	24

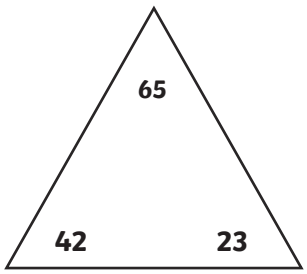

42	+	23	=	65
23	+	42	=	65
65	-	23	=	43
65	-	42	=	23

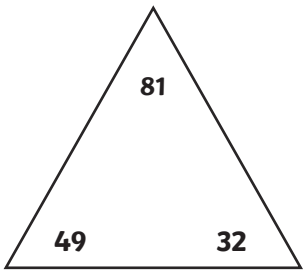

49	+	32	=	81
32	+	49	=	81
81	-	49	=	32
81	-	32	=	49

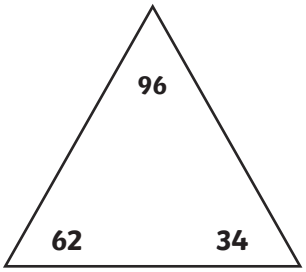

62	+	34	=	96
34	+	62	=	96
96	-	62	=	34
96	-	34	=	62