Subtract with 2-Digits 1

1a. Write a calculation to match the bar model below and complete the answer.

47	
35	

☐ – ☐ = ☐

VF

Subtract with 2-Digits 1

1b. Write a calculation to match the chart below and complete the answer.

65	
33	

☐ – ☐ = ☐

VF

2a. True or false?

73 – 41 = 32

VF

2b. True or false?

39 – 24 = 14

VF

3a.

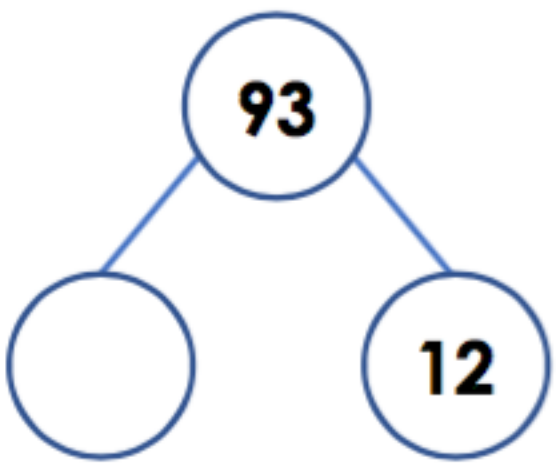

Circle the correct answer.

72 81 71

VF

3b.

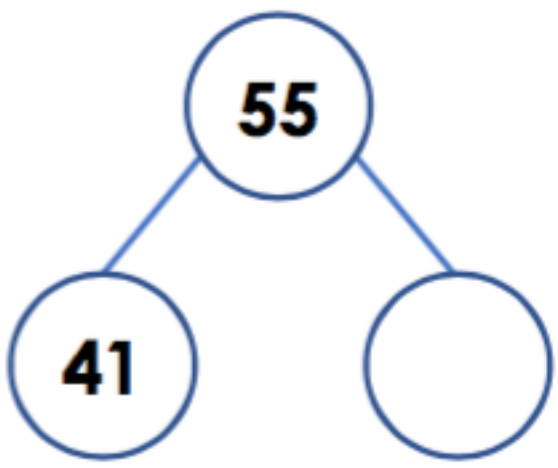

Circle the correct answer.

14 16 13

VF

4a. Work out the calculation below.

33	
20	

VF

4b. Work out the calculation below.

73	
23	

VF

© Classroom Secrets Limited 2020

Visit kids.classroomsecrets.co.uk for online games to support learning.

Join our Group: Coronavirus Home Learning Support for Teachers and Parents