 Name .....

Ordering

Write each set of numbers in order from smallest to largest. Always write the smallest number in the smallest box.

1.

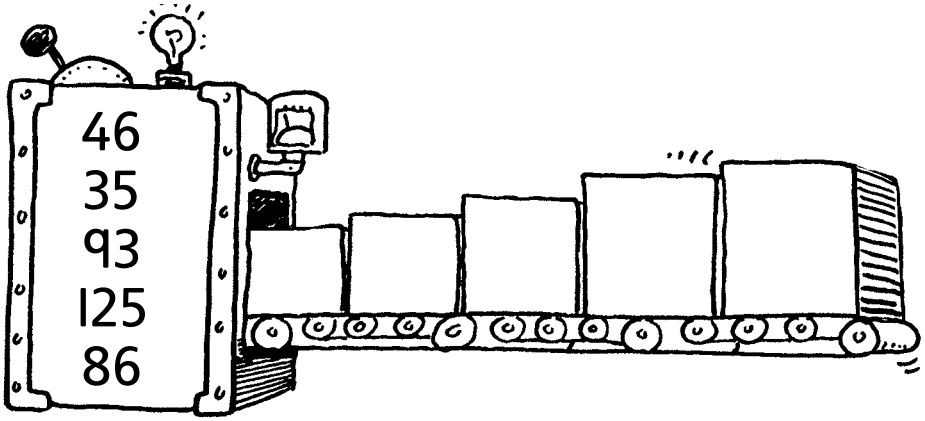

2.

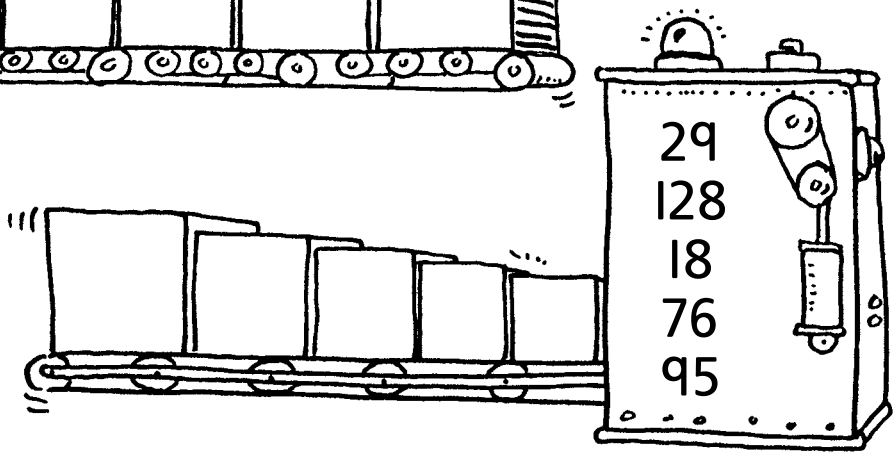

3.

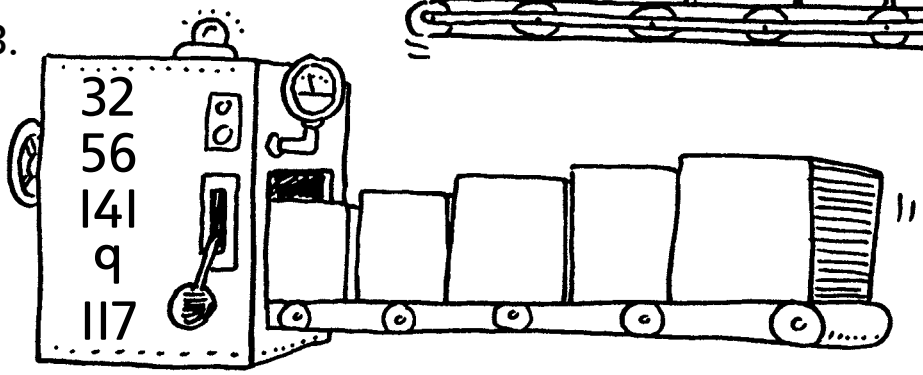

4.

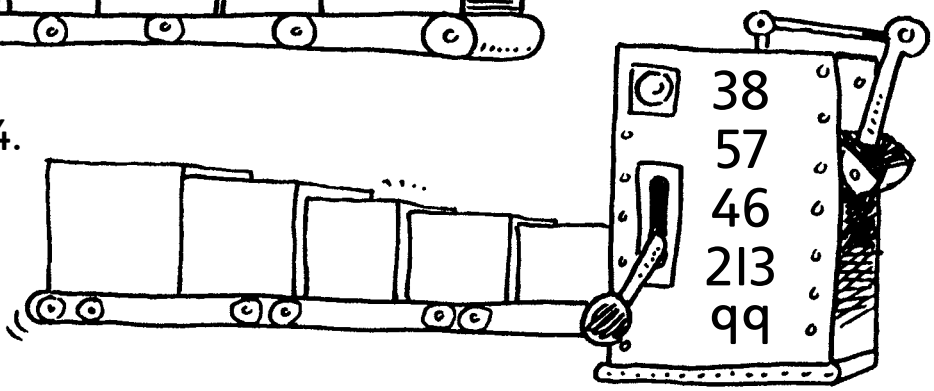

5.

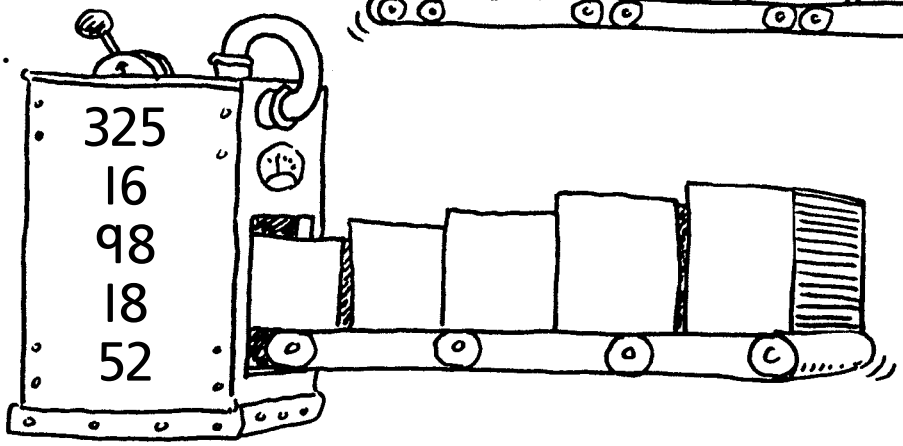

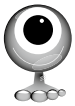

I can write numbers in order

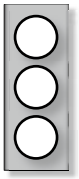

Heinemann Active Maths First Level Exploring Number PPM © Pearson Education Limited 2010