Write the area of each shape.

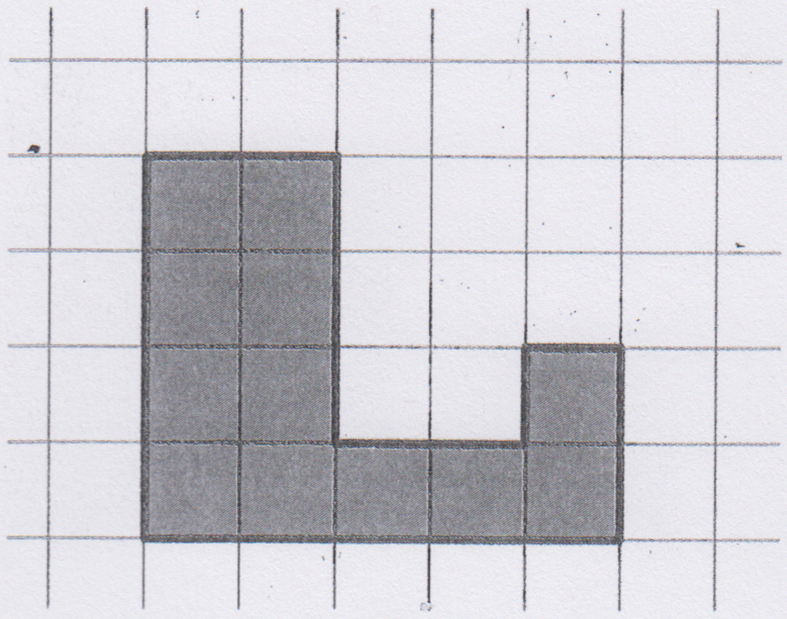

____ squares

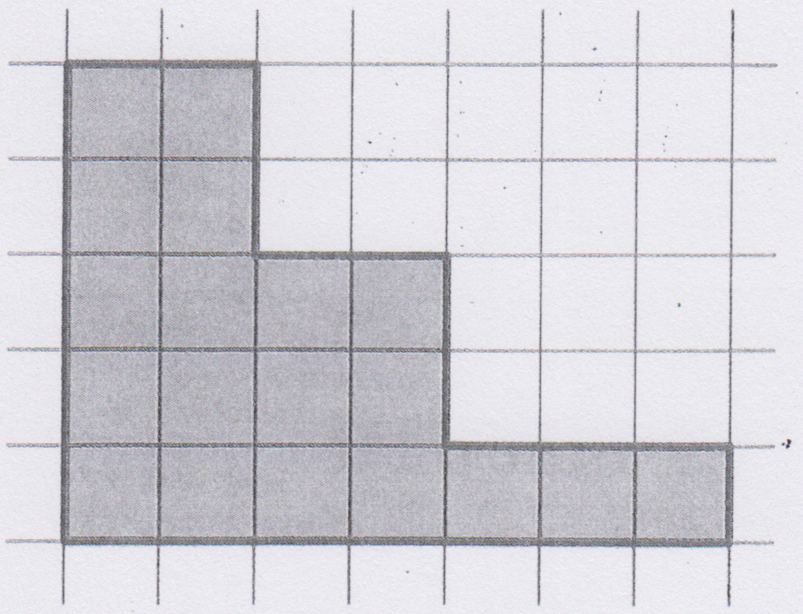

____ squares

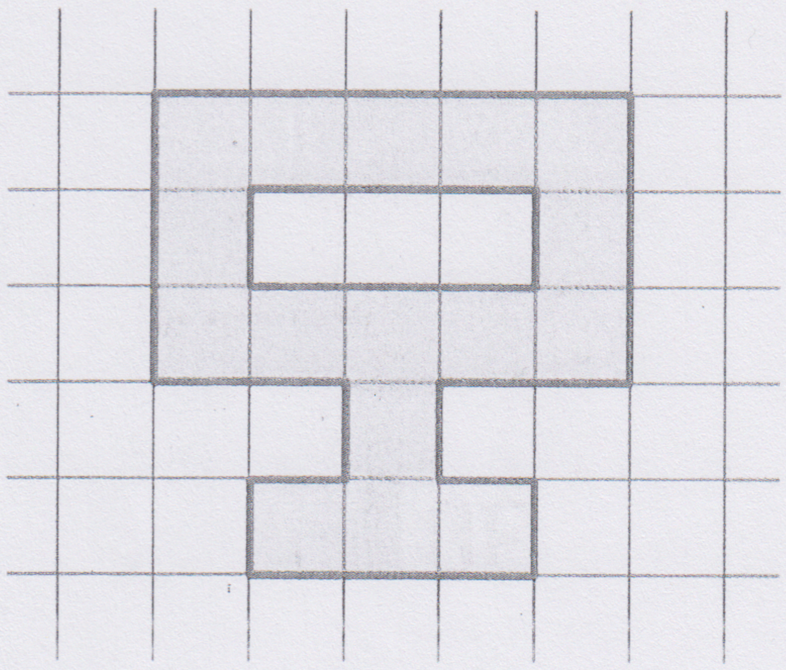

____ squares

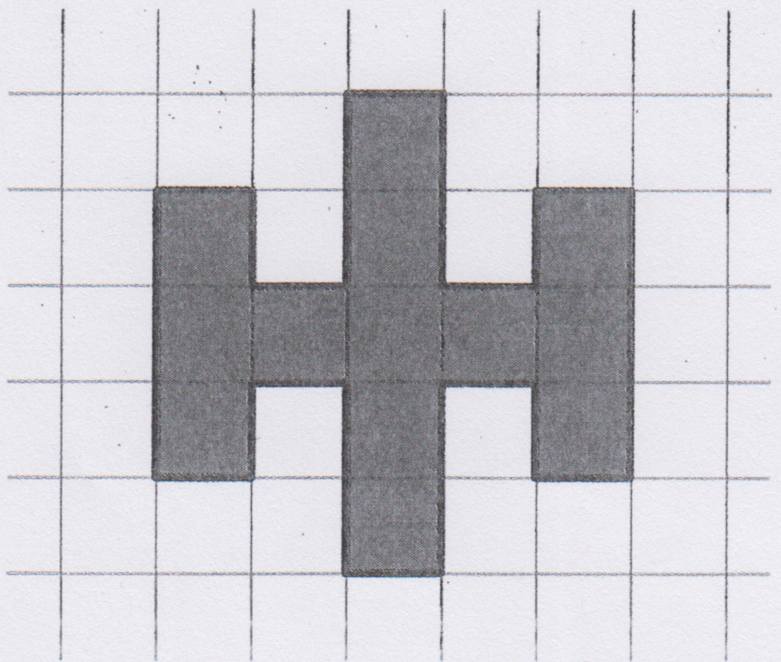

____ squares

Tick (✓) the shape with the greatest area.
Cross (✗) the shape with the smallest area.

Draw and colour shapes with an area of:

8 squares

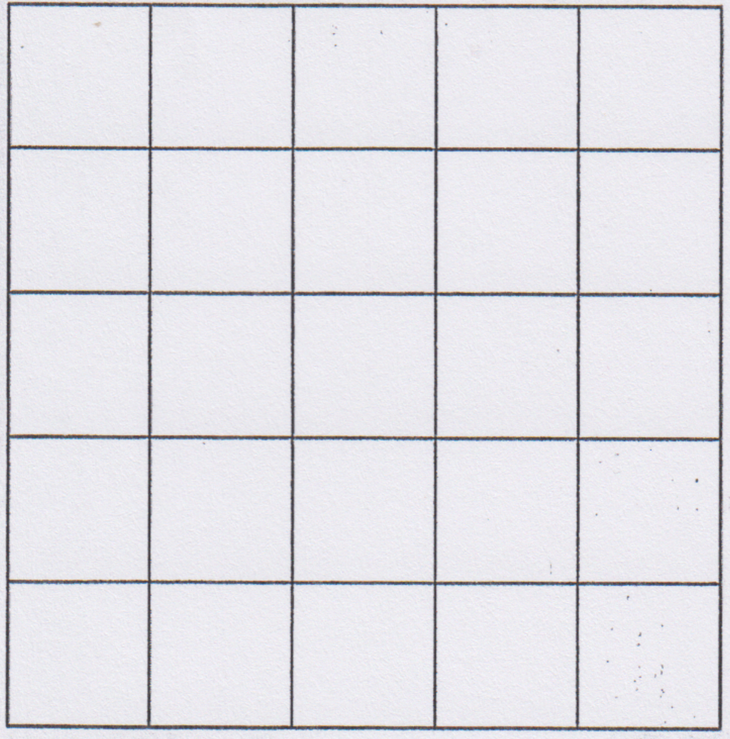

12 squares

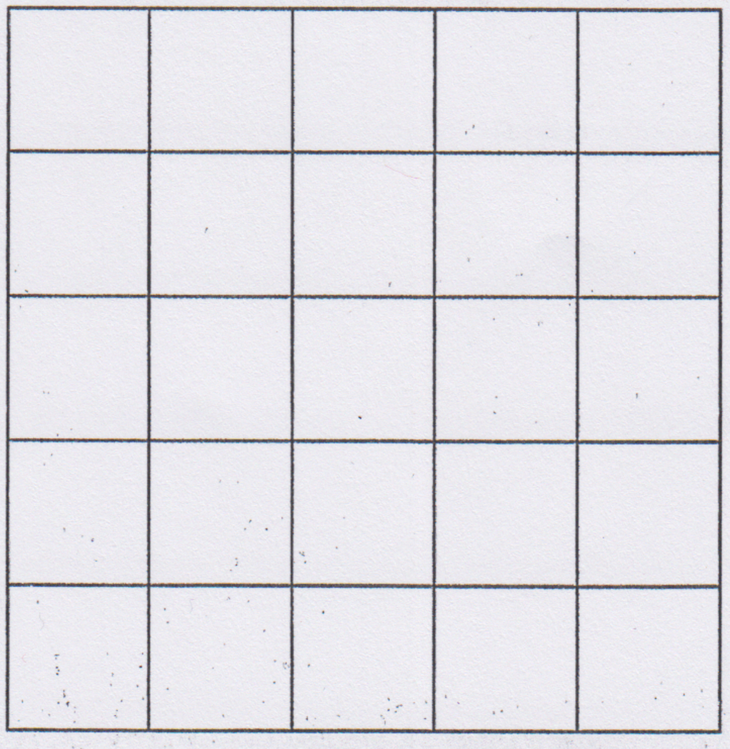

20 squares.

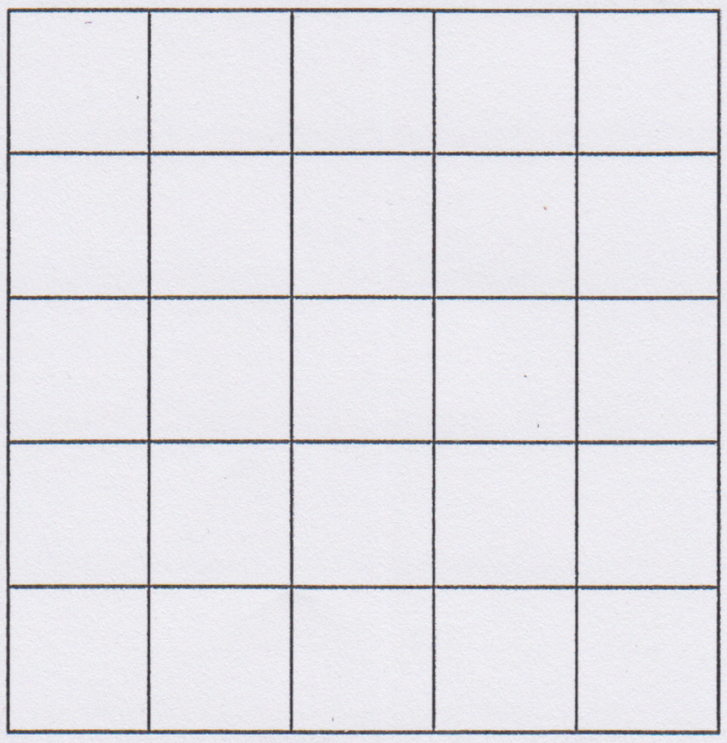