How Much Money is in my Piggy Bank?

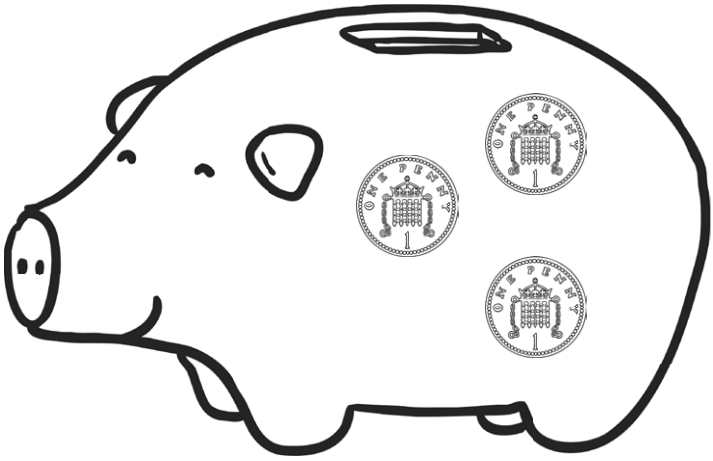

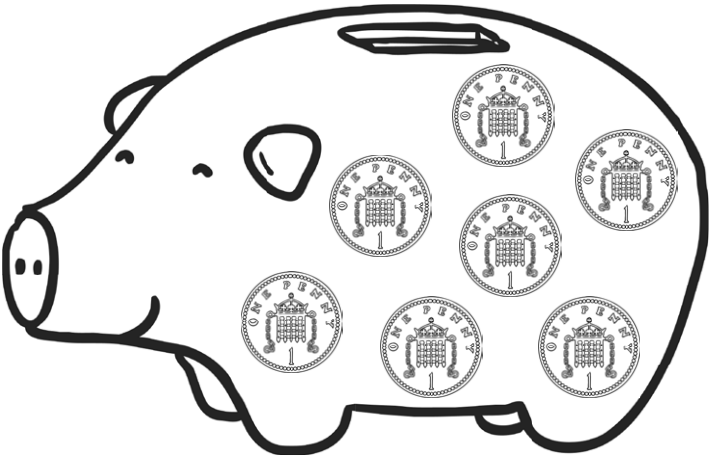

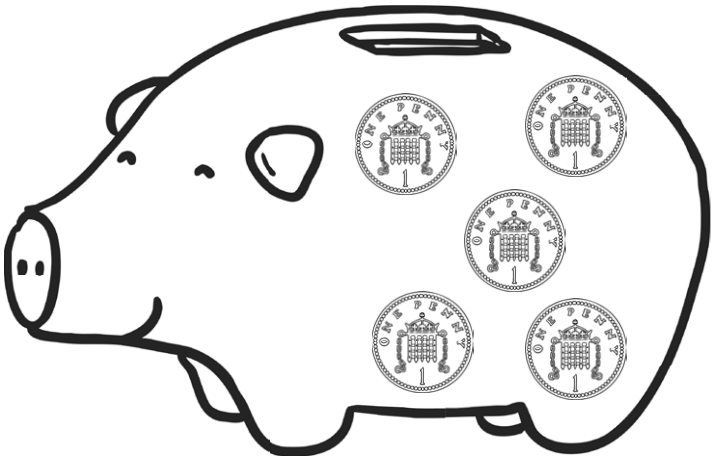

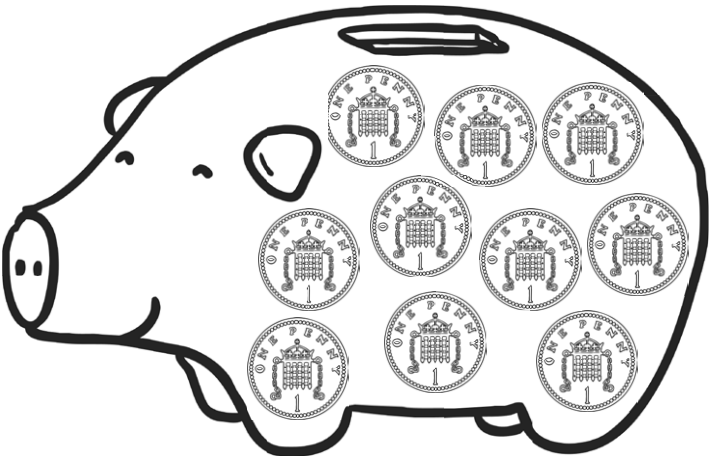

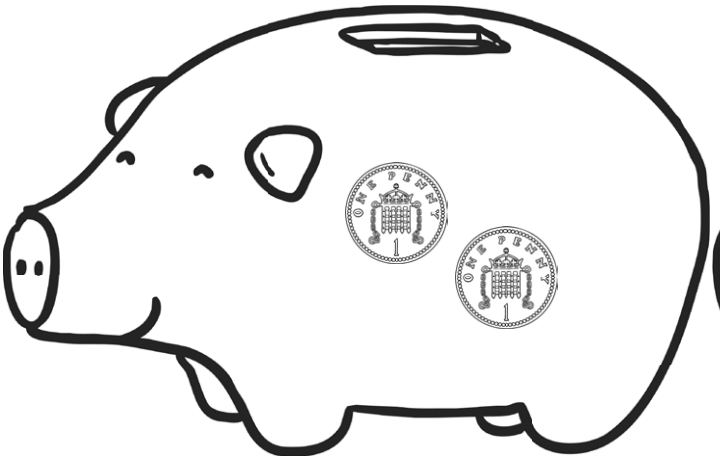

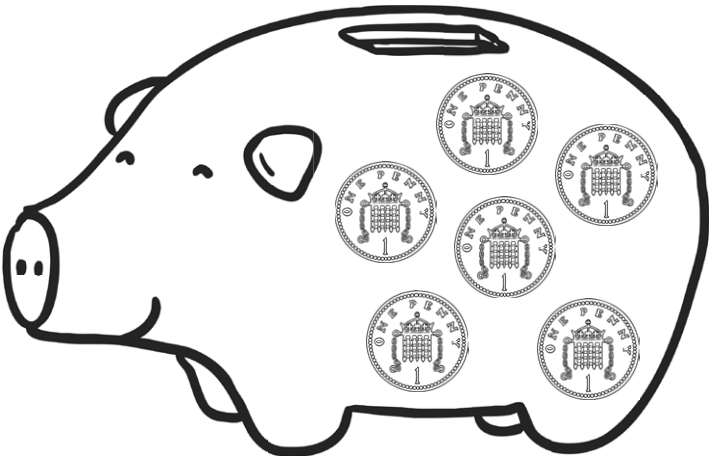

How Much Money is in my Piggy Bank?

Put the correct amount of money in each of the piggy banks.

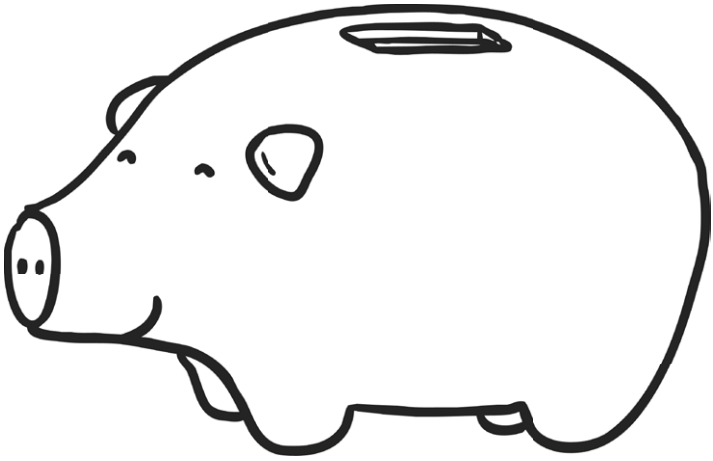

2p

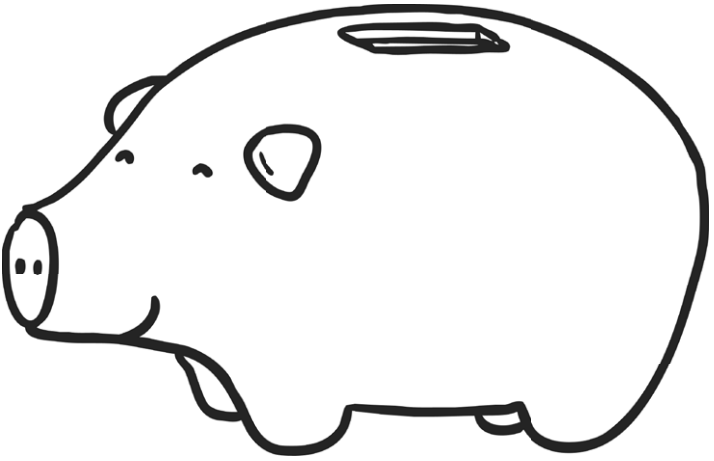

5p

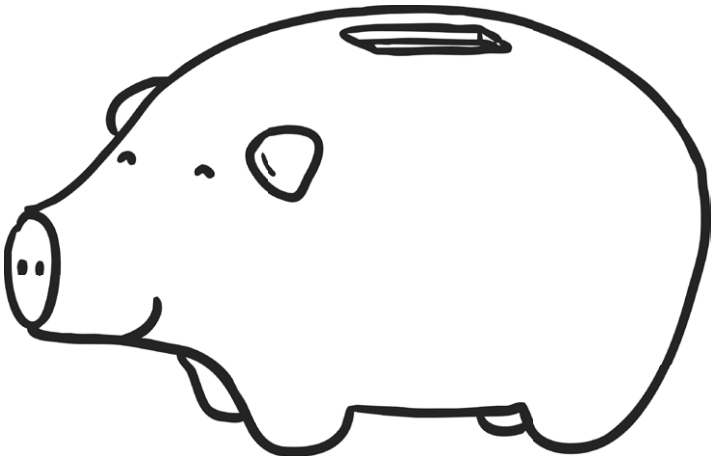

7p

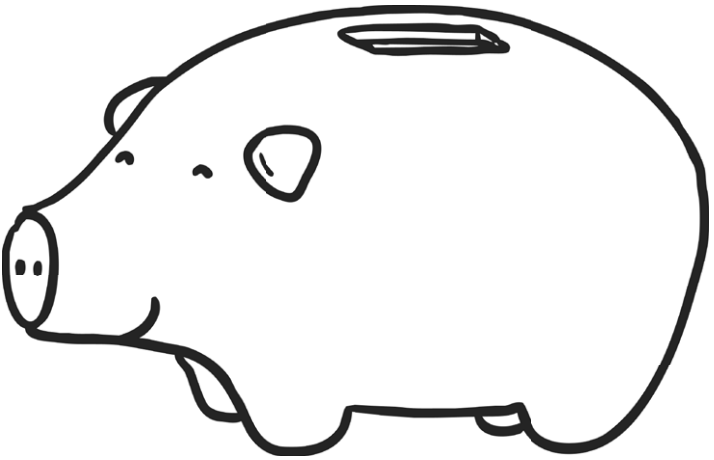

8p

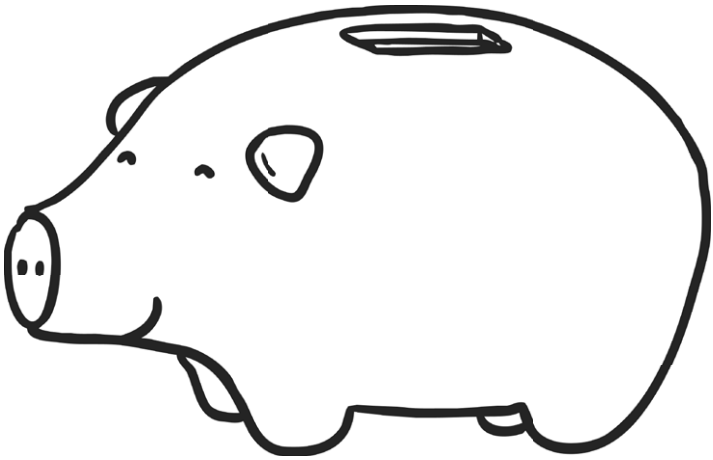

9p

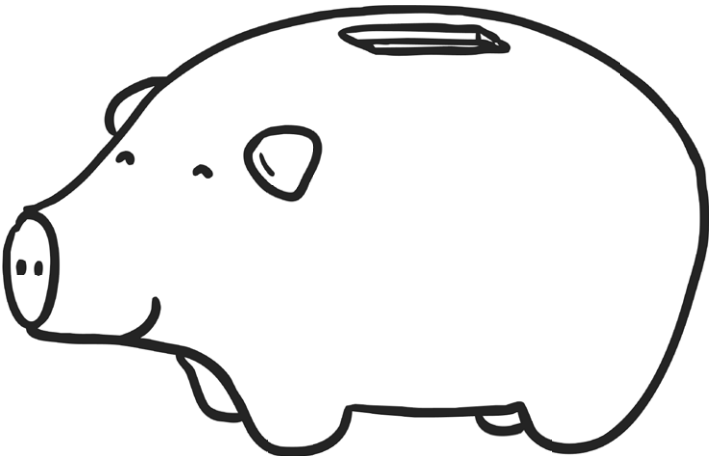

10p

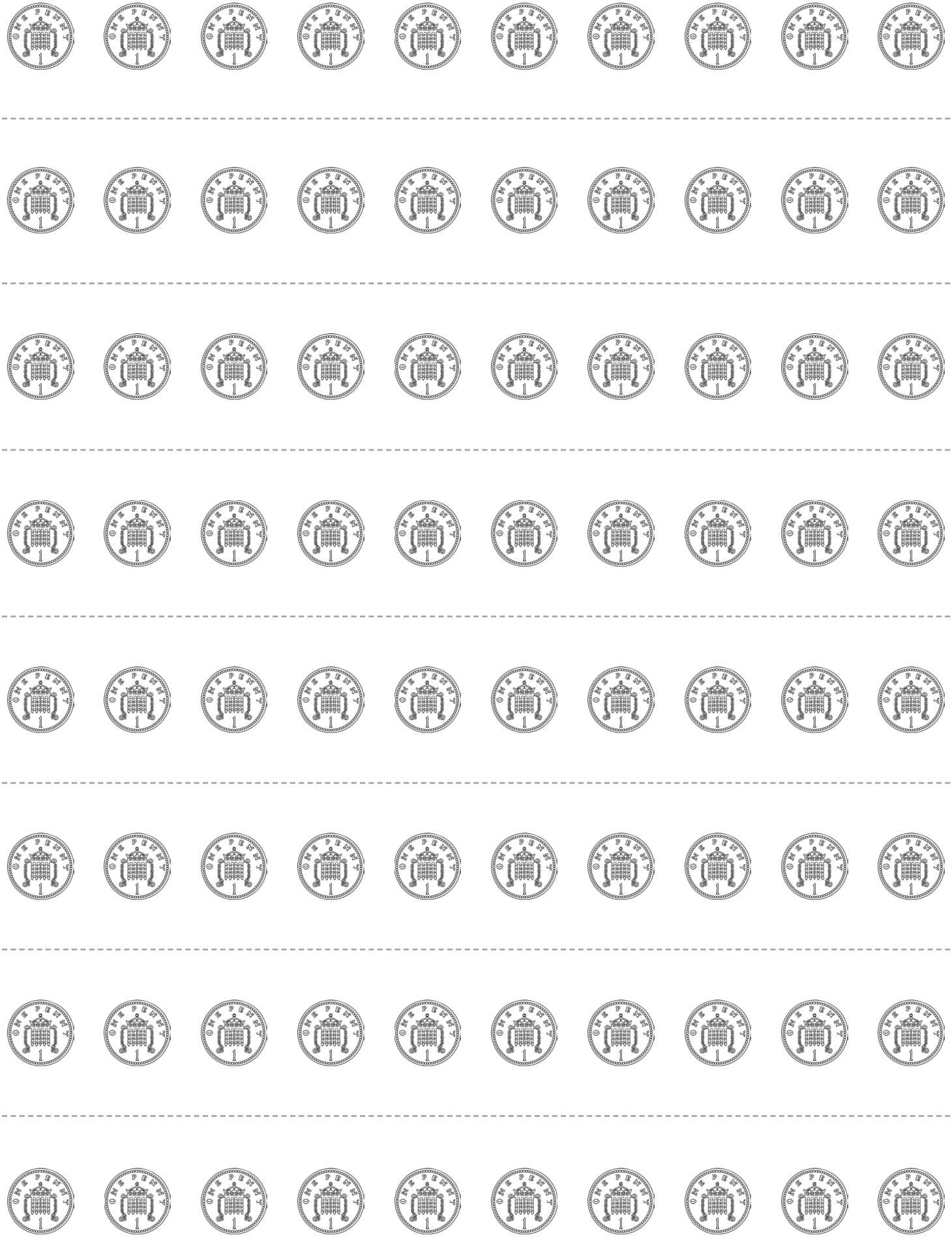