Addition within 10 Pictorial and Abstract Noughts and Crosses

Can you make a line of correct number sentences?

Take turns to cover the number bonds with the correct pictorial representation.

2 + 8 =	1 + 9 =	5 + 5 =
2 + 7 =	3 + 7 =	8 + 1=
4 + 6 =	3 + 4 =	6 + 1 =

visit twinkl.com

Addition within 10 Pictorial and Abstract Noughts and Crosses

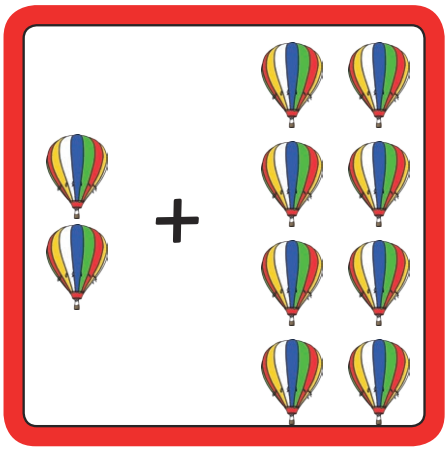

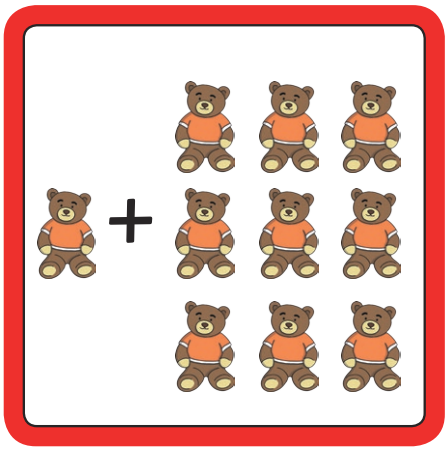

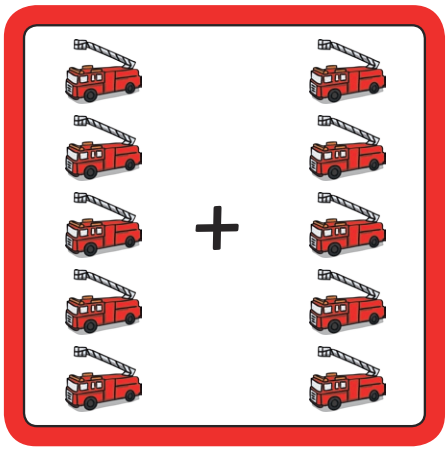

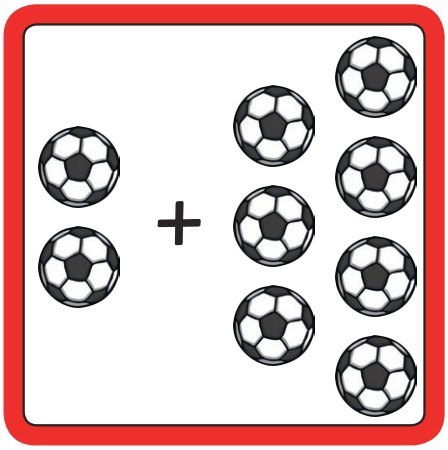

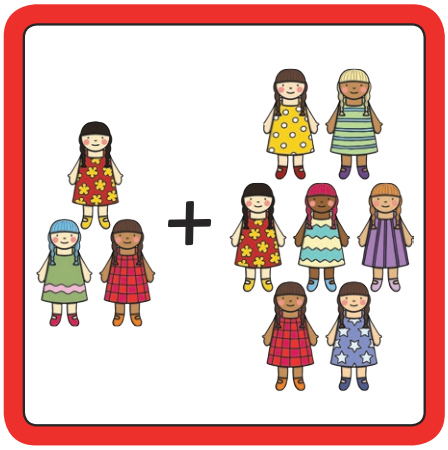

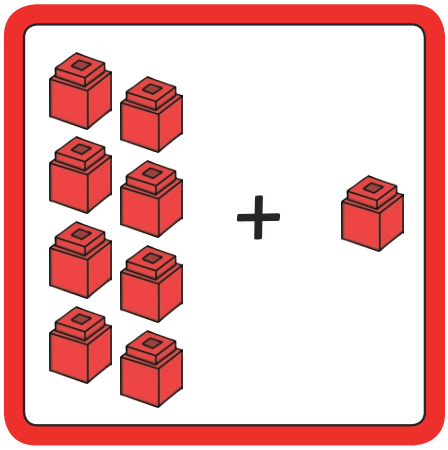

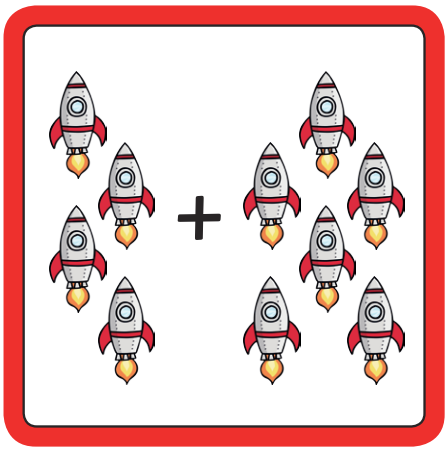

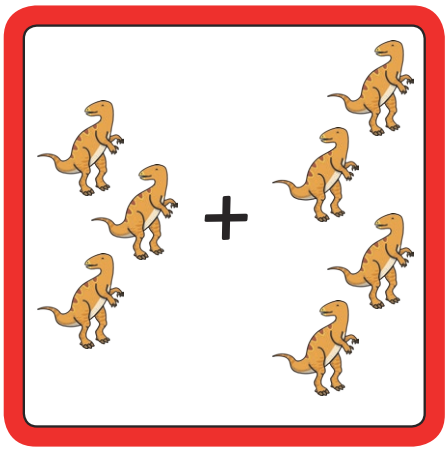

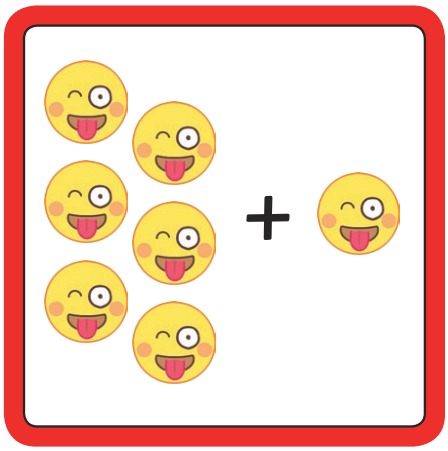

Cut out these cards to play.

visit twinkl.com

Addition within 10 Pictorial and Abstract Noughts and Crosses

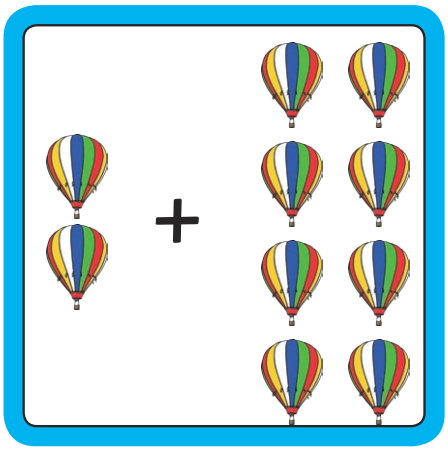

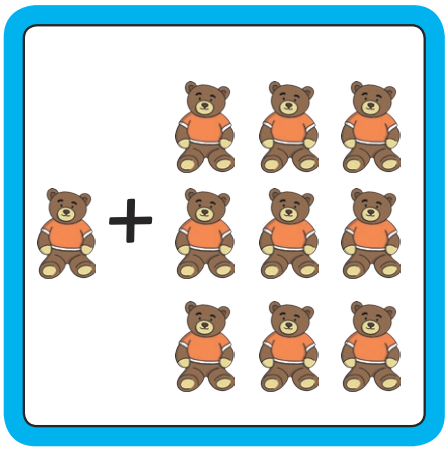

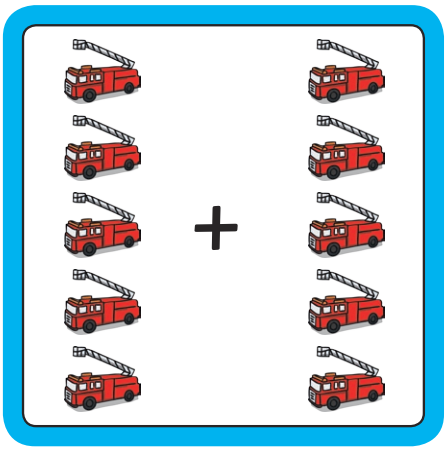

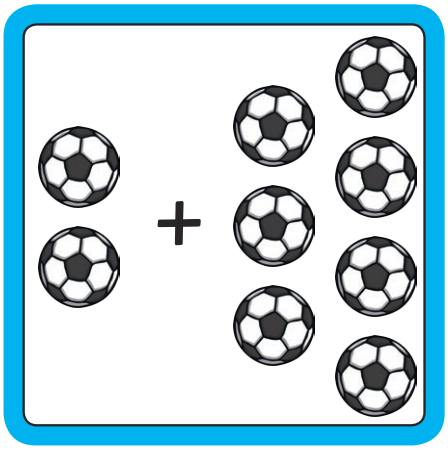

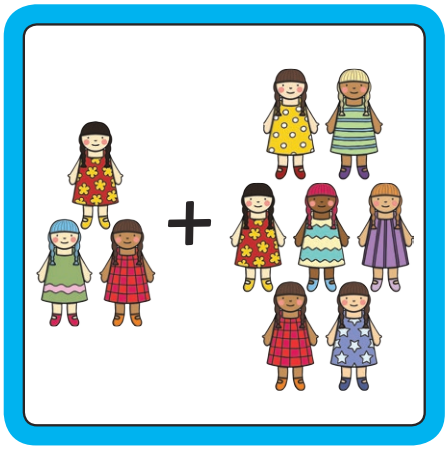

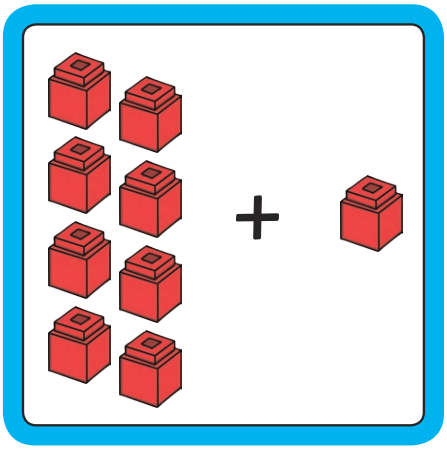

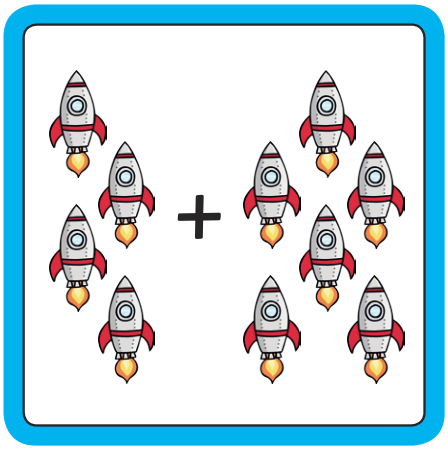

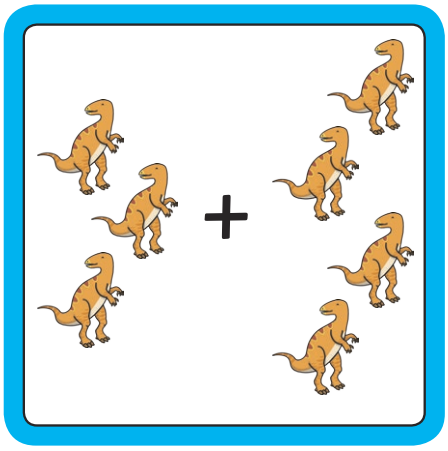

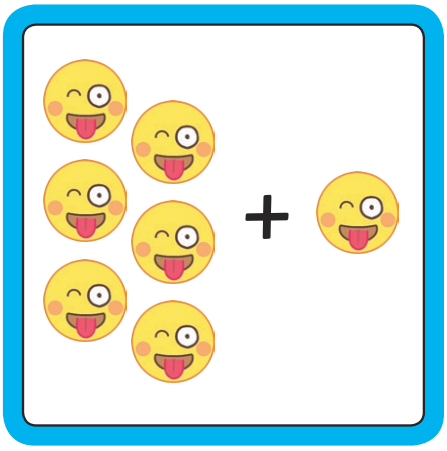

Cut out these cards to play.

visit twinkl.com